Rose Tree Media School District
Summer 2023 Reading & Math

Entering 4th Grade

Glenwood Elementary School

Indian Lane Elementary School

Media Elementary School

Rose Tree Elementary Huskies

Name _____

Congratulations new fourth graders!

You have worked very hard this school year and learned a lot! It is important to maintain those skills over the summer so you can start strong next year. In this booklet, you will find your summer math and reading work. Complete your summer math practice by following the directions for each page. There is space in this summer booklet to show and explain your work. There are also games to play with friends and family. You will also find your summer reading work in this booklet. Look for resources for the family and a reading log.

Have a safe and happy summer!

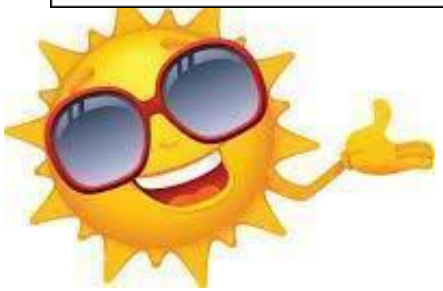

I ♥ math

Summer Math Practice Directions: Complete the following tasks throughout the summer. Use the space on each handout to choose your answer, show your work, and/or explain your thinking when needed.

1. On Monday, the doughnut shop sold 54 cups of coffee before noon and 10 more cups of coffee after noon. How many cups of coffee did the doughnut shop sell on Monday?

a. 44 b. 54 c. 64 d. 59

2. There were 47 people at last night's concert. We expect 10 less people to come tonight. How many people do we expect to come tonight?

a. 47 b. 37 c. 57 d. 27

3. Which means the same as 400 + 20 + 3?

a. 40,203 b. 400,203 c. 4,023 d. 423

4. Which means the same as 525?

a. 500+200+50 b. 500+20+5 c. 50+20+5 d. 500+20+50

5. Which means the same as 4 tens 14 ones

a. 44 b. 414 c. 54 d. 4014

6. Which means the same as 6 hundreds 7 tens 13 ones

a. 673 b. 671 c. 683 d. 613

7. In which number does the 4 have the GREATEST value?

a. 5364 b. 4635 c. 6435 d. 3645

8. In which number does the 6 have the LEAST value?

a. 9628 b. 2986 c. 8962 d. 6289

9.

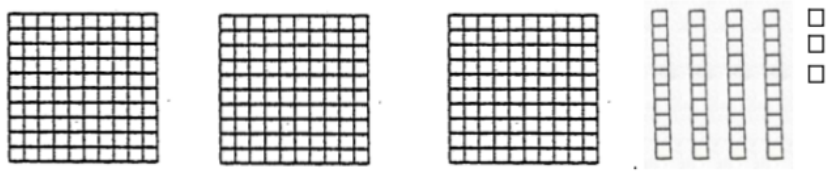

Which number is represented by

a. 334 b. 443 c. 1343 d. 343

10.

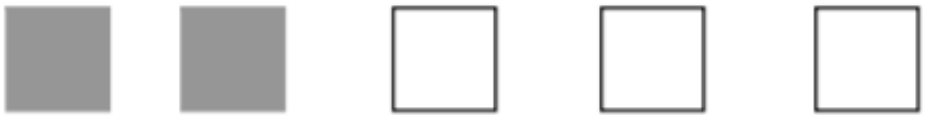

What fraction of the group is shaded?

a. ½ b. 2/3 c. 3/2 d. 2/5

11.

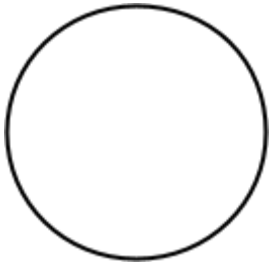

Shade ¼ of this circle.

12. Which list shows the numbers in order from LEAST to GREATEST?

a. 53, 63, 54, 62 b. 54, 53, 62, 63 c. 53, 54, 62, 63 d. 53, 63, 54, 62

13. Cleo spent $19 at the store. Sebastian spent $28. ABOUT how much did they both spend all together?

a. $30 b. $40 c. $50 d. $60

14.

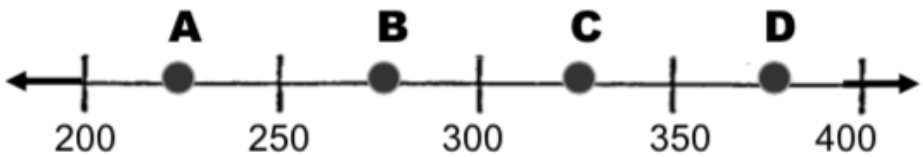

The number 265 would be closest to which point marked on the number line? Circle the correct point A, B, C, or D on the line.

15. Sydney had 6 plants in her front yard and 4 plants in her backyard. Which number sentence could be used to find out how many plants Sydney had all together?

a. 6 x 4 = _____ b. 6 – 4 = _____ c. 6 + 4 = _____

16. Write a story problem that can be solved using the number sentence 17 – 9 = _____

17. Solve.

$$\begin{array}{r} 95 \\ -\ 62 \\ \hline \end{array}$$

18. Solve.

$$\begin{array}{r} 52 \\ +27 \\ \hline \end{array}$$

19. The Peterson family went on a 300-mile boat trip. On the first day they traveled 65 miles. On the second day of their trip, they went 35 miles. How many miles did the family travel on these two days?

20. A paint store ordered an extra 125 cans of paint for a special sale. On Monday, the store sold 31 cans of paint. On Tuesday, 53 cans of paint were sold. How many more cans of paint were sold on Tuesday than on Monday? How many more cans of paint does the store need to sell?

21. Elijah needs to add 395 to 789. Which of the following is the BEST for Eljah to use to ESTIMATE the sum?

a. 400 + 700 b. 400 + 800 c. 300 + 800 d. 300 + 700

22. Mrs. Garcia had $80 to spend on presents for her students. She spent $39.37 on notebooks and pencils. ABOUT how much money did Mrs. Garcia have left?

23.

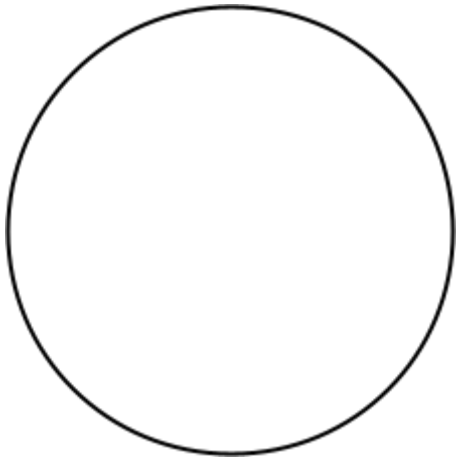

When Erin looked at her watch it showed 4:00. Erin knew she had 20 minutes to wait until she could leave for the beach. Draw a clock in the circle to show what time Erin left for the beach.

24.

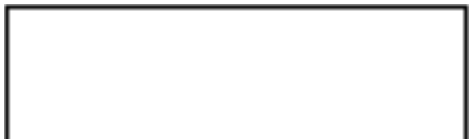

The clock says 9:15. What time will it be in a **half hour**? Write the time in the rectangle

as it would look on a digital clock.

25.

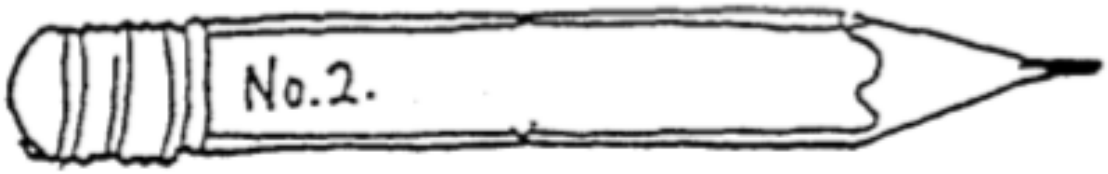

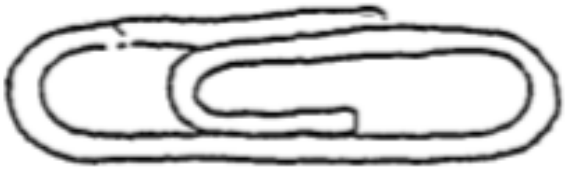

ABOUT how many paperclips would be the same length as the pencil? _____

26.

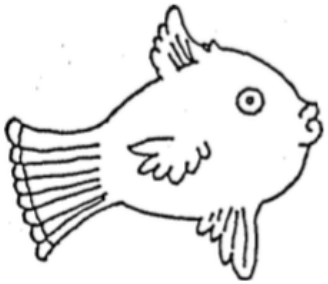

Use a ruler to measure the length of the fish to the NEAREST centimeters. Label your answer. _____

27. Draw a trapezoid.

28.

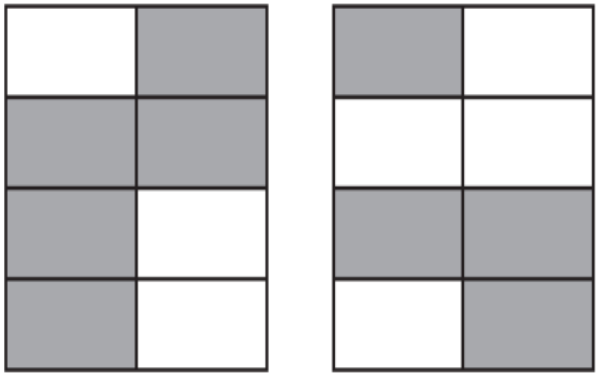

Two rectangles are each divided into equal sections. Some of the sections in each rectangle are shaded. Which number sentence correctly compares the fraction of each rectangle that is shaded?

(A) $\frac{5}{8} < \frac{4}{8}$

(B) $\frac{5}{8} > \frac{4}{8}$

(C) $\frac{5}{3} < \frac{4}{4}$

(D) $\frac{5}{3} > \frac{4}{4}$

29. The shape of a note card is a rectangle. The area of the note card is 42 square inches. The length of one side of the note card is 7 inches. Which pair of equations can be used to find the perimeter, in inches, of the note card?

(A) $42 \div 7 = \square$
$2 + \square \times 2 + 7 = \text{perimeter}$

(B) $42 \div 7 = \square$
$2 \times \square + 2 \times 7 = \text{perimeter}$

(C) $42 \times 7 = \square$
$2 + \square \times 2 + 7 = \text{perimeter}$

(D) $42 \times 7 = \square$
$2 \times \square + 2 \times 7 = \text{perimeter}$

Show all your work when solving these problems.

30. Kareem is playing a game that uses play money. The shape of each piece of play money is a rectangle. The play money is 5 inches long and 2 inches wide. What is the area, in square inches, of each piece of play money used in Kareem's game?

31. Mrs. Barry has 4 big dogs and 1 small dog. She feeds the big dog 2 scoops of dog food each day. She feeds the small dog 1 scoop of dog food each day. How many scoops of dog food does Mrs. Barry feed to her dogs each day?

32. Dad makes toast for his family. He has 6 plates. He puts 2 pieces of toast onto each plate. Write and solve an equation that can be used to find the total number of pieces of toast Dad makes.

33. A store sold 942 shirts. The store sold 519 red shirts and 237 white shirts. The rest of the shirts sold were blue. How many blue shirts were sold by the store?

1. Bo gives 42 pencils to 7 students. Each student receives the same number of pencils. Which two equations could be used to find the number of pencils each student gets?

   Ⓐ $42 \div 7 = 6$ and $5 \times 7 = 35$
   Ⓑ $42 \div 1 = 42$ and $1 \times 42 = 42$
   Ⓒ $42 \div 7 = 6$ and $7 \times 6 = 42$
   Ⓓ $7 \times 7 = 49$ and $42 \div 6 = 7$

2. Which numbers are **NOT** multiples of 9? Choose all that apply.

   ☐ 1 ☐ 27
   ☐ 3 ☐ 29
   ☐ 9

3.

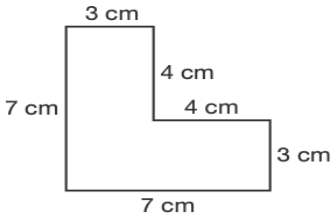

What is the area of the figure?

   Ⓐ 30 square centimeters
   Ⓑ 33 square centimeters
   Ⓒ 37 square centimeters
   Ⓓ 43 square centimeters

4. Which comparison is true?

   Ⓐ $2 \times 7 > 7 \times 3$
   Ⓑ $5 \times 8 < 5 \times 9$
   Ⓒ $1 \times 2 = 1 \times 4$
   Ⓓ $6 \times 7 < 7 \times 5$

5. Write the missing factors and products.

×	☐	☐	3
6	12		
☐			24
2	4	8	
☐			21

6. There are 3 lines of people waiting to enter a museum. Each line has 9 people. How many people are in line? Show your work.

7. The front yard at Matt's house is a rectangle. The area of the yard is 48 square meters. His yard is 6 meters wide. How long is Matt's front yard? Show your work.

8. Sean cleaned up the beach near his apartment. He picked up 23 pieces of plastic, 44 pieces of paper, and 12 pieces of wood. How many total objects did Sean pick up? Show your work.

Copyright © Pearson Education, Inc., or its affiliates. All Rights Reserved.

1. A radio station plays 9 commercials every hour. How many commercials are played in 8 hours?

   Ⓐ 54 commercials
   Ⓑ 56 commercials
   Ⓒ 63 commercials
   Ⓓ 72 commercials

2. Luis has $26 to spend at the fair. He spends $8 on food and the rest of his money on games. If the games cost $2 each, how many games did he play?

   Ⓐ 6 games
   Ⓑ 8 games
   Ⓒ 9 games
   Ⓓ 16 games

3. Matthew has 4 dogs. He gives each dog 2 treats every day. How many treats do all of the dogs get in 5 days?

   Ⓐ 11 treats
   Ⓑ 20 treats
   Ⓒ 30 treats
   Ⓓ 40 treats

4. Ava draws a rectangle with an area of 18 square centimeters. What are the possible side lengths of the rectangle? Choose all that apply.

   ☐ 2 centimeters by 9 centimeters
   ☐ 3 centimeters by 5 centimeters
   ☐ 4 centimeters by 4 centimeters
   ☐ 6 centimeters by 3 centimeters
   ☐ 9 centimeters by 2 centimeters

5.

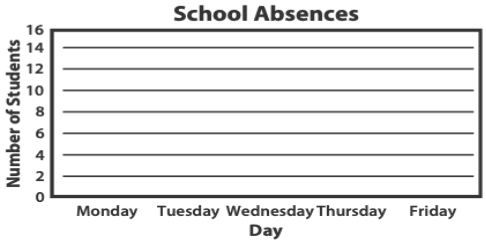

Use the table to complete the bar graph.

DATA

School Absences	
Day	**Number of Students**
Monday	14
Tuesday	8
Wednesday	12
Thursday	10
Friday	6

6. Write the correct symbol, >, <, or = in the circle to compare the expressions. Explain how you can compare the expressions without computing.

   36 ÷ 4 ◯ 36 ÷ 6

Copyright © Pearson Education, Inc., or its affiliates. All Rights Reserved.

1.

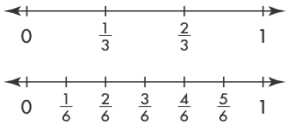

Which fraction is equivalent to $\frac{2}{3}$?

Ⓐ $\frac{1}{6}$ Ⓒ $\frac{3}{6}$

Ⓑ $\frac{2}{6}$ Ⓓ $\frac{4}{6}$

2. On Friday night, 289 people attended the school play. On Saturday night, 315 people attended. How can you use place value to find the total number of people for both days?

Ⓐ $(2 + 8 + 9) + (3 + 1 + 5)$

Ⓑ $(2 + 80 + 900) + (3 + 10 + 500)$

Ⓒ $200 + 300 + 10 + 5$

Ⓓ $(200 + 300) + (80 + 10) + (9 + 5)$

3. Which equation is true?

Ⓐ $9 \div 1 = 9$

Ⓑ $3 \div 0 = 3$

Ⓒ $2 \div 2 = 2$

Ⓓ $6 \div 1 = 0$

4. These fractions refer to the same whole. Which of these comparisons are correct? Choose all that apply.

☐ $\frac{3}{8} > \frac{3}{4}$

☐ $\frac{1}{4} < \frac{4}{6}$

☐ $\frac{1}{2} < \frac{7}{8}$

☐ $\frac{2}{4} = \frac{1}{2}$

☐ $\frac{1}{3} > \frac{4}{6}$

5. During the year, Rachel walked 115 miles, biked 180 miles, and ran 111 miles. How many miles did she travel? Round to the nearest ten to estimate, and then write and solve an equation.

6. Look at the shaded products in the multiplication table shown. What pattern do you notice? Explain why the pattern works.

x	0	1	2	3	4	5	6
0	0	0	0	0	0	0	0
1	0	1	2	3	4	5	6
2	0	2	4	6	8	10	12
3	0	3	6	9	12	15	18
4	0	4	8	12	16	20	24
5	0	5	10	15	20	25	30
6	0	6	12	18	24	30	36

Copyright © Pearson Education, Inc., or its affiliates. All Rights Reserved.

1.

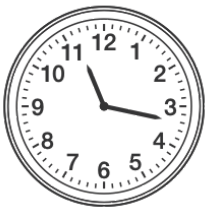

Pablo arrives for soccer practice at the time shown on the clock below.

At what time does Pablo arrive at soccer practice?

Ⓐ 10:43

Ⓑ 11:05

Ⓒ 11:17

Ⓓ 12:43

2. What is the missing factor?
$90 \times \square = 90$

Ⓐ 0

Ⓑ 1

Ⓒ 2

Ⓓ 3

3. In the soccer league, a team receives 3 points for a win, 1 point for a tie, and 0 points for a loss. Mario's team has 6 wins, 1 tie, and 3 losses. How many points does Mario's team have?

Ⓐ 7 points

Ⓑ 18 points

Ⓒ 19 points

Ⓓ 22 points

4. Big Bend National Park has about 870 oak trees. Brazos Bend State Park has about 565 oak trees. About how many more oak trees does Big Bend National Park have than Brazos Bend State Park? Use rounding to the nearest ten to estimate.

5. There are 4 rows of cars in the parking garage. There are 6 cars parked in each row. What is the total number of cars parked?

6. David says the product of 3×80 is 240? Rosie says the product is 2,400. Who is correct? Explain.

7. Marsha measures the capacity of her mother's water pitcher. Should Marsha use milliliters or liters to measure the capacity? Explain.

Copyright © Pearson Education, Inc., or its affiliates. All Rights Reserved.

1. Millie got on the bus at 8:45 A.M. and got off the bus at 9:03 A.M. How long was Millie's bus ride?

   Ⓐ 3 minutes
   Ⓑ 15 minutes
   Ⓒ 18 minutes
   Ⓓ 63 minutes

2. Which expression does **NOT** need regrouping to solve?

   Ⓐ $560 - 482$
   Ⓑ $321 - 186$
   Ⓒ $473 - 234$
   Ⓓ $689 - 576$

3. Jake has 6 packages of thank-you notes. Each package contains 8 notes. Which of the following shows a way Jake can find how many notes he has in all?

   Ⓐ $(8 \times 3) + (8 \times 3)$
   Ⓑ $(8 \times 2) + (8 \times 2) + (8 \times 2) + (8 \times 2)$
   Ⓒ $(6 \times 3) + (6 \times 3)$
   Ⓓ $(6 \times 8) + (6 \times 8)$

4. Which is equivalent to $\frac{6}{8}$?

   Ⓐ $\frac{3}{4}$
   Ⓑ $\frac{4}{6}$
   Ⓒ $\frac{2}{3}$
   Ⓓ $\frac{1}{2}$

5.

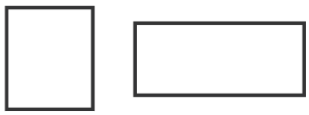

Look at the polygons. Name 2 attributes that both polygons have.

6. Which metric unit should you use to estimate the mass of a bagel? Explain.

7. Jasmine breaks a large array into two smaller arrays. One array is 4×8 and the other array is 2×8. What was the original array?

8. Noah has 189 cards in his card collection. Round the number of cards to the nearest ten, and then round it to the nearest hundred.

Copyright © Pearson Education, Inc., or its affiliates. All Rights Reserved.

1.

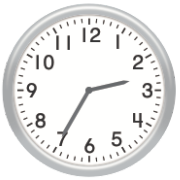

Geoff left school at the time shown on the clock. Which of the following is a way to write this time?

Ⓐ 2:35
Ⓑ 3:35
Ⓒ 7:13
Ⓓ 30 minutes after 2

2. Which of the following is the best estimate for the capacity of a coffee mug?

Ⓐ 25 mL
Ⓑ 250 mL
Ⓒ 25 L
Ⓓ 250 L

3. Zoe draws a quadrilateral that is convex, has 2 pairs of parallel sides, and 4 equal sides. Which of the following could best name the quadrilateral Zoe draws? Select all that apply.

☐ parallelogram
☐ rectangle
☐ rhombus
☐ square
☐ trapezoid

4. Grace does 3 sets of 50 jumping jacks. How many jumping jacks does she complete in all? Show how to use a number line to solve.

5. Which of the following fractions are closer to 0 than to 1?

$\frac{1}{4}, \frac{7}{8}, \frac{3}{3}, \frac{1}{3}, \frac{3}{8}, \frac{6}{8}$

6. Wanda draws a square and Will draws an equilateral triangle. If all sides of both shapes are each 12 centimeters long, are their perimeters the same? Explain.

Copyright © Pearson Education, Inc., or its affiliates. All Rights Reserved.

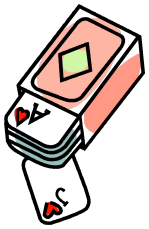

Math Card Games

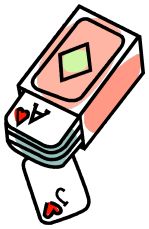

If you have a deck of cards, you can play any of these games and practice your math while you're having fun!

Go Fish: (addition) Use a deck of cards from 0-10 (Take out the face cards and have wild cards be 0 and Aces be 1). Play "Go Fish" to add numbers up to 10. (Ex: Sally has the number 4, so she asks her mother for the number 6 because 4+6=10.)

War: (addition or multiplication) Divide the deck of cards evenly. Each player will put out two cards and add them together. Whoever has the highest sum will take all cards. The object is to take the whole deck. This can also be done with multiplication. Whoever has the highest product will take all cards.

Number Family Rummy: (fact families) Use a deck of 40 cards: Four suits of ace through ten. The goal is to make families of three cards that are related by addition or subtraction. For example: 5, 5, and 10 are a family because 5+5=10, and 10-5=5. 6, 3, and 9 are a family because 6+3=9, 9-6=3, and 9-3=6. Shuffle the deck and deal 6 cards to each player. Place the remaining cards face down in a pile. If you have any families of cards, place them aside. If you don't have any families, you may draw one from the pile and discard one of your own. You may also discard the one that you picked up, if you don't want it. The first player to get rid of all 6 cards (2 fact families) is the winner. Remember that the ace equals one.

Flip Up: (addition or multiplication)
This game is played by two people with a deck of cards. Remove the jokers and face cards. Shuffle the deck and deal the cards face down. Each player flips over a card from his or her pile. The first player to call out the correct answer (can be sum or product depending on focus skill) gets to collect the flipped over cards. If a player calls out the wrong answer the other player gets the cards. Players continue until all the cards have been flipped over. The winner is the player with the most cards at the end.

Make 10: (addition)
Remove the face cards from a deck. Deal 12 cards face up. Players take turns finding and removing combinations of cards that add up to 10. When both the players agree that no more tens are possible, more cards are dealt. This game helps students recognize parts of 10, an important step in learning to add and subtract base 10 numbers.

Flash: (like Headbands) (addition/subtraction or multiplication/division) In this game for three players, one student is the leader and the other two are the players. The two players each draw a card and, without looking at it, hold it up to their foreheads so that everyone else can see it. The leader announces the sum (or product if doing multiplication) of the two cards. Each player must figure out which card is on his or her own forehead. When both players have figured out their cards, a new leader is chosen and the game continues. Try playing this game with four or five players for a challenge!

Build a Number: (multiple operations – similar to the game "24") When playing this game with younger children, remove the face cards; with older kids, make Jacks worth 11, Queens 12 and Kings 13. If your deck has Jokers, make them worth 0.
Each group of 2-5 students selects a target number from 1-30. Five cards are then flipped face up, and the object is for students to make a number sentence using all five cards with any operations to reach the target number.
For example, suppose the target number is 20 and the cards in play are 5, 5, 6, 2, and Ace (worth 1). One winning combination is: $5 \times 2 + 5 + 6 - 1 = 20$. Another is $(6 \times 5) - (2 \times 5 \times 1)$. Also, $(6 \div 2) \times 5 + (5 \times 1)$ works, as do many more.
The first player to find a winning combination keeps the cards and chooses the next target number. If no combination is found in about a minute, flip over another card and try to make a combination using six cards.
To keep the game fair for players of different abilities, introduce the rule that if a player hasn't made a combination in three rounds, he or she may make combinations using four of the five cards; other players must use five.

Multiplication Zone: (multiplication and estimation)
This game for two to four players encourages the use of multiplication facts and estimation. Jacks are worth 11, Queens 12 and Kings 0 or 13. Each player is dealt 10 cards.

A card from the remaining stack is flipped face up. Its value is multiplied by 10, and players try to find a pair of cards whose product is in that "decade." For example, if the flipped card is a six, then the zone is any number in the sixties (60-69), so a winning pair would be 9 and 7 (product 63) or 12 and 5 (product 60), etc.
Any player who can make a pair removes those cards from his or her hand. Play continues until one player's hand is empty.

Math Facts Goals Sheet

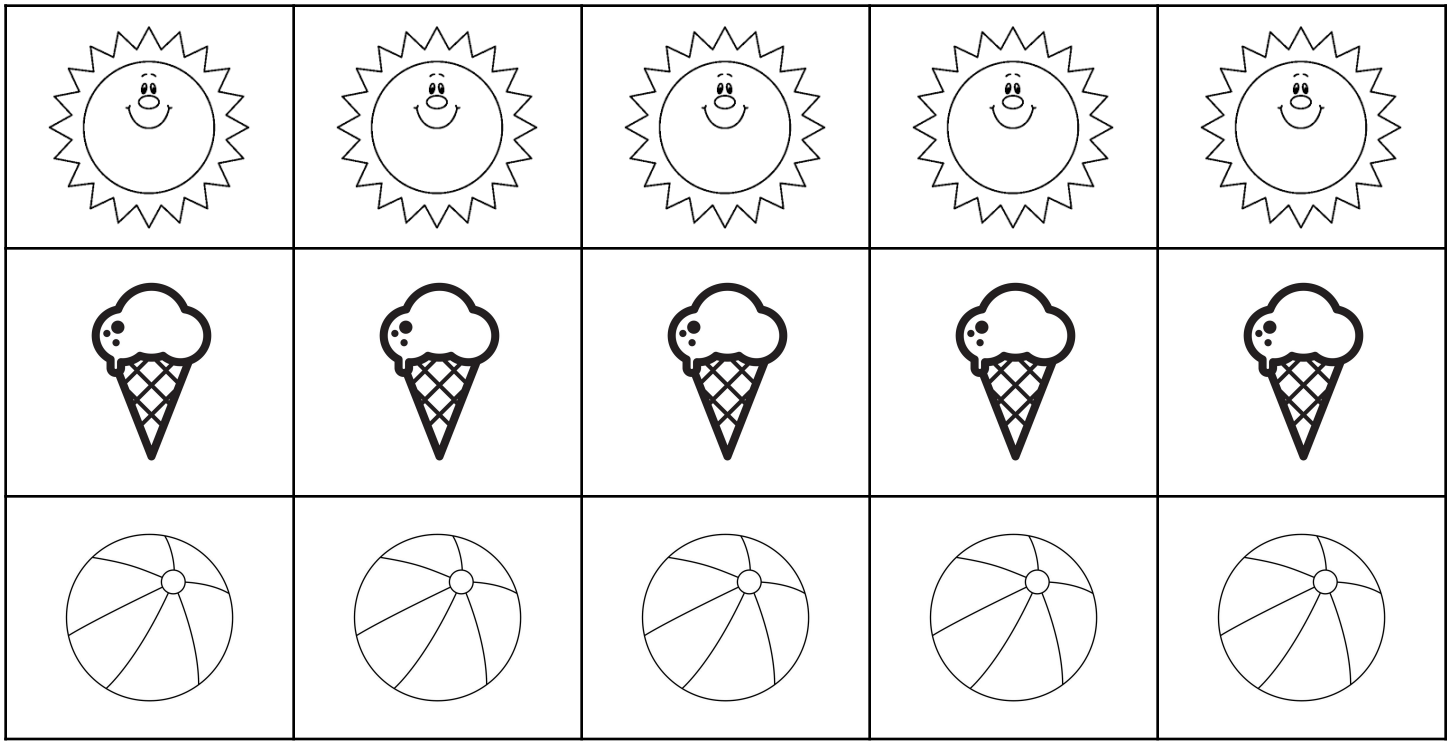

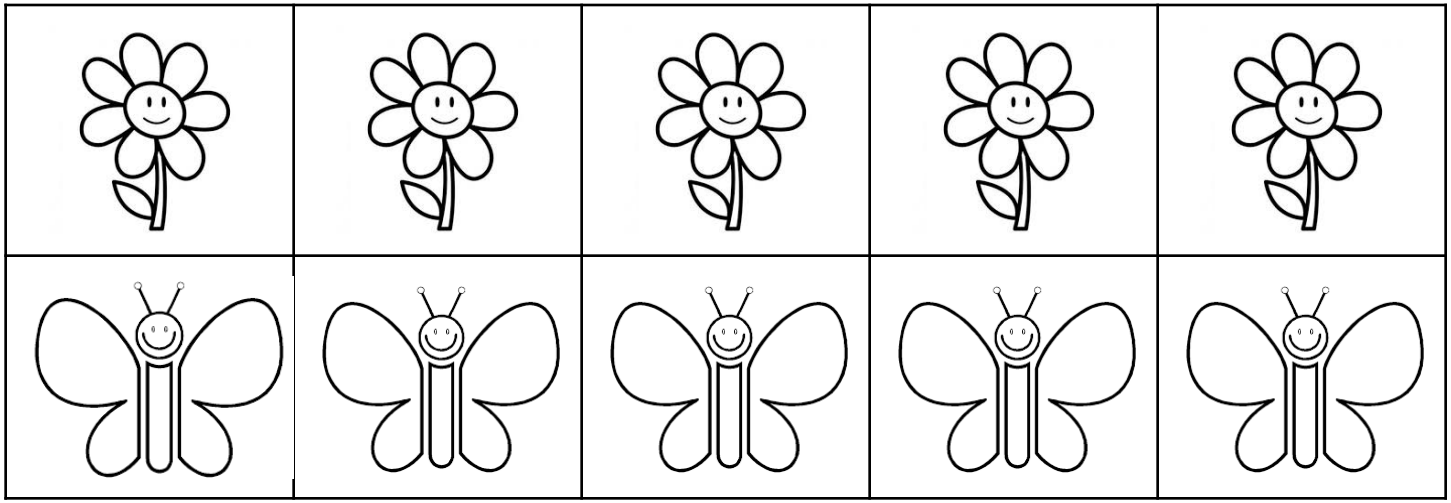

Directions: Fill in one square every time you practice your math facts for at least 5 minutes.

Math Facts Practice Chart

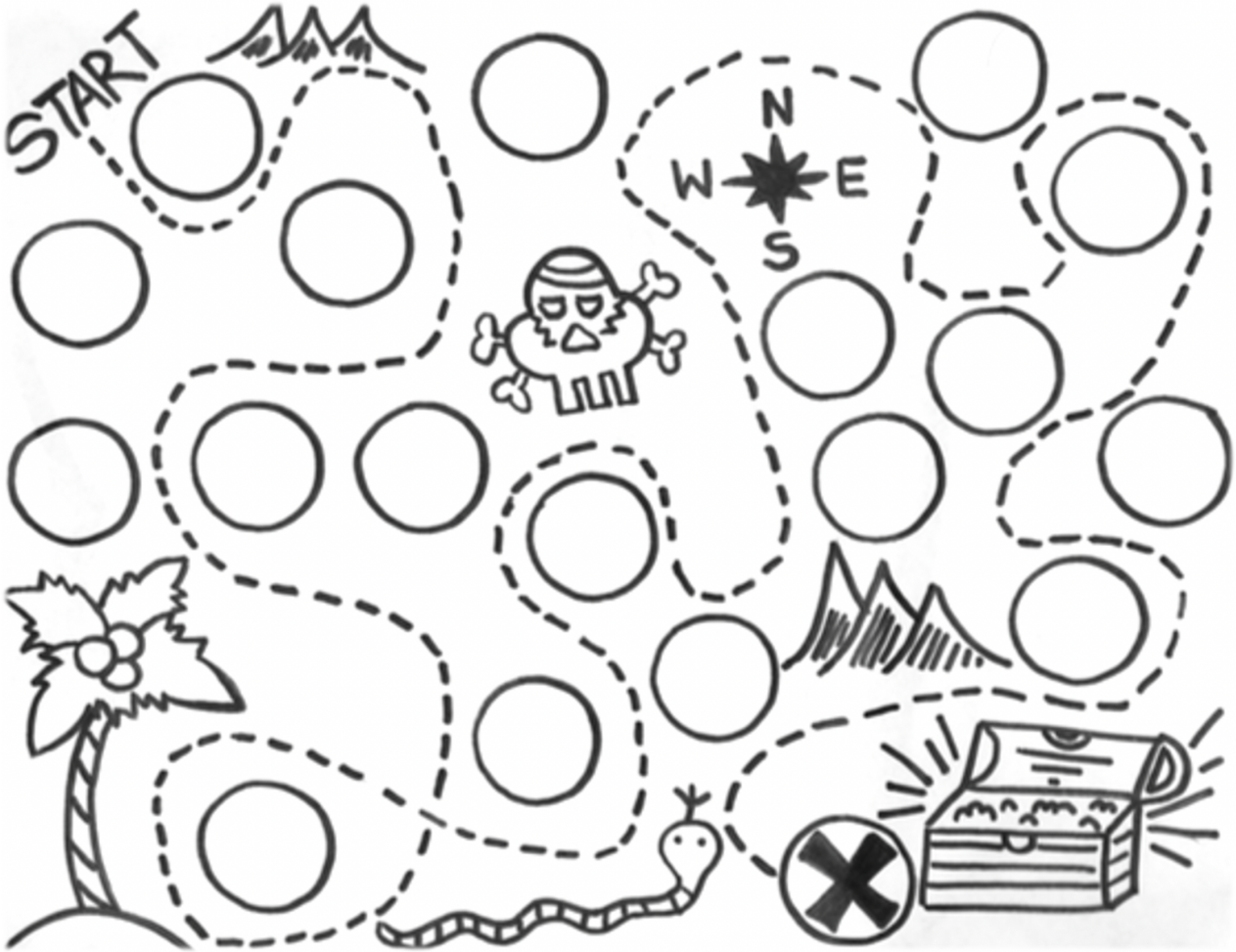

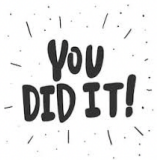

Directions: Write your initials in one circle every day that you practice math facts.

START
N
W
E
S

YOU
DID IT!

12 Fun Ways to Practice Math Facts

1. **Ask your child math facts**
   Ask your child math facts as you are making dinner or riding in the car.

2. **Roll the Dice**
   Borrow the dice from your favorite board game. Practice adding, subtracting, multiplying or dividing the amounts on its faces.

3. **Play Math Bingo.**
   Make up your own board. Use math fact cards to see if you can get Bingo!

4, **Get Hands-on**
   Use items like Cheerios, marbles, or pencils. Put them in small groups and count them.

5.

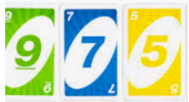

Use Cards
   Use cards from your Uno or Go Fish games. Add, subtract or multiply them.

6. **Race to 100**
   Borrow a set of dice from another game. Roll the dice, then add or multiply the numbers. Record your score. The first person to get to a predetermined number, like 100, wins.

8. **Create a Math Concentration Memory game.**
   Use math facts cards or make your own with index cards. Place the cards down. Each player turns over two cards to see if there is a match.

9.

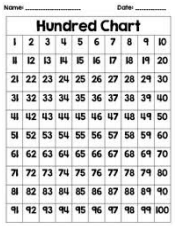

Skip Counting
   Counting by 2s, 5s, 10s, and so on can be fun to do together as your child hears patterns in numbers. You can also show the skipping on a hundred chart.

Name: ..... Date: .....

Hundred Chart									
1	2	3	4	5	6	7	8	9	10
11	12	13	14	15	16	17	18	19	20
21	22	23	24	25	26	27	28	29	30
31	32	33	34	35	36	37	38	39	40
41	42	43	44	45	46	47	48	49	50
51	52	53	54	55	56	57	58	59	60
61	62	63	64	65	66	67	68	69	70
71	72	73	74	75	76	77	78	79	80
81	82	83	84	85	86	87	88	89	90
91	92	93	94	95	96	97	98	99	100

10. **Math Toss**

    Toss a balloon or ball around the room with your child. As you toss, call out a math fact. The goal is for him to call out the answer before passing it on.

11. **Fact of the Day**

    If your child is having difficulty with just a few facts, choose one of them at a time and make it the “fact of the day.” Post the fact in a place where it will be seen often. Then ask your child frequently during the day to tell you the answer.

12.

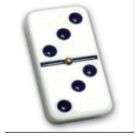

Dominoes Fun - Each pair gets 20 dominoes. Turn over two at a time. Add, subtract or multiply the dots. The person with the higher number gets to keep all four dominoes.

Get to Zero 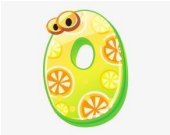

This game provides students practice subtracting from 999.

Materials:

- Three dice
- Paper and pencil

Game instructions:

1. On a sheet of paper, each player needs to write his or her names and the number 999 under them.

2. A player rolls the three dice, then arranges the three numbers in some order and subtracts that 3-digit number from 999 (for example, 235, 352, 532 and so on). The other players should also check the player's work.

3. The players take turns rolling the die to make their special number and subtracting that number from their total.

4. The winner is the first player to reach 0, but they must get to 0 exactly!

Note: At any time, a player may choose to roll only one or two dice instead of three dice. If the only numbers a player can make are larger than his remaining score, the player loses this turn.

* Activity from https://www.youcubed.org/tasks/get-to-zero/

Summer Reading

Family Resources and Reading Log

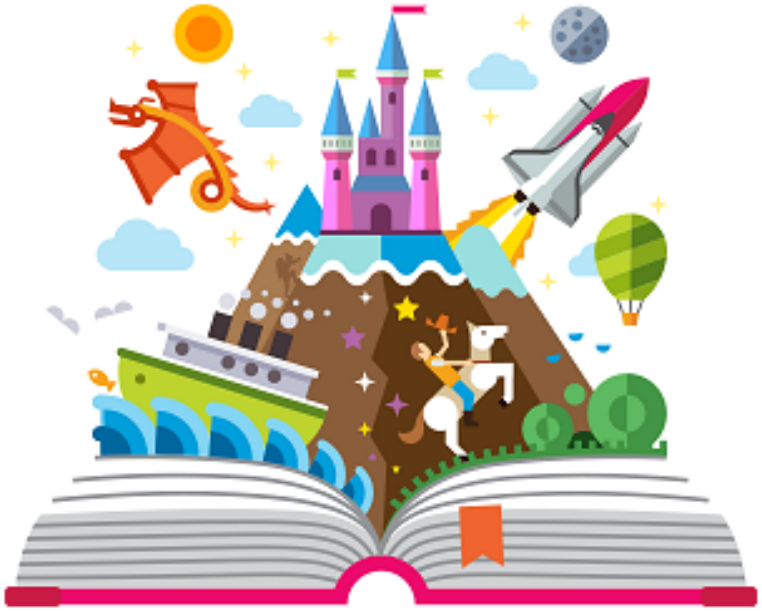

CHOOSING THE RIGHT BOOKS

When reading with your child you want to find the "Goldilocks" of books. You want a book that's not too hard, not too easy but one that is just right. Use these tips to find a book that is just right for your child.

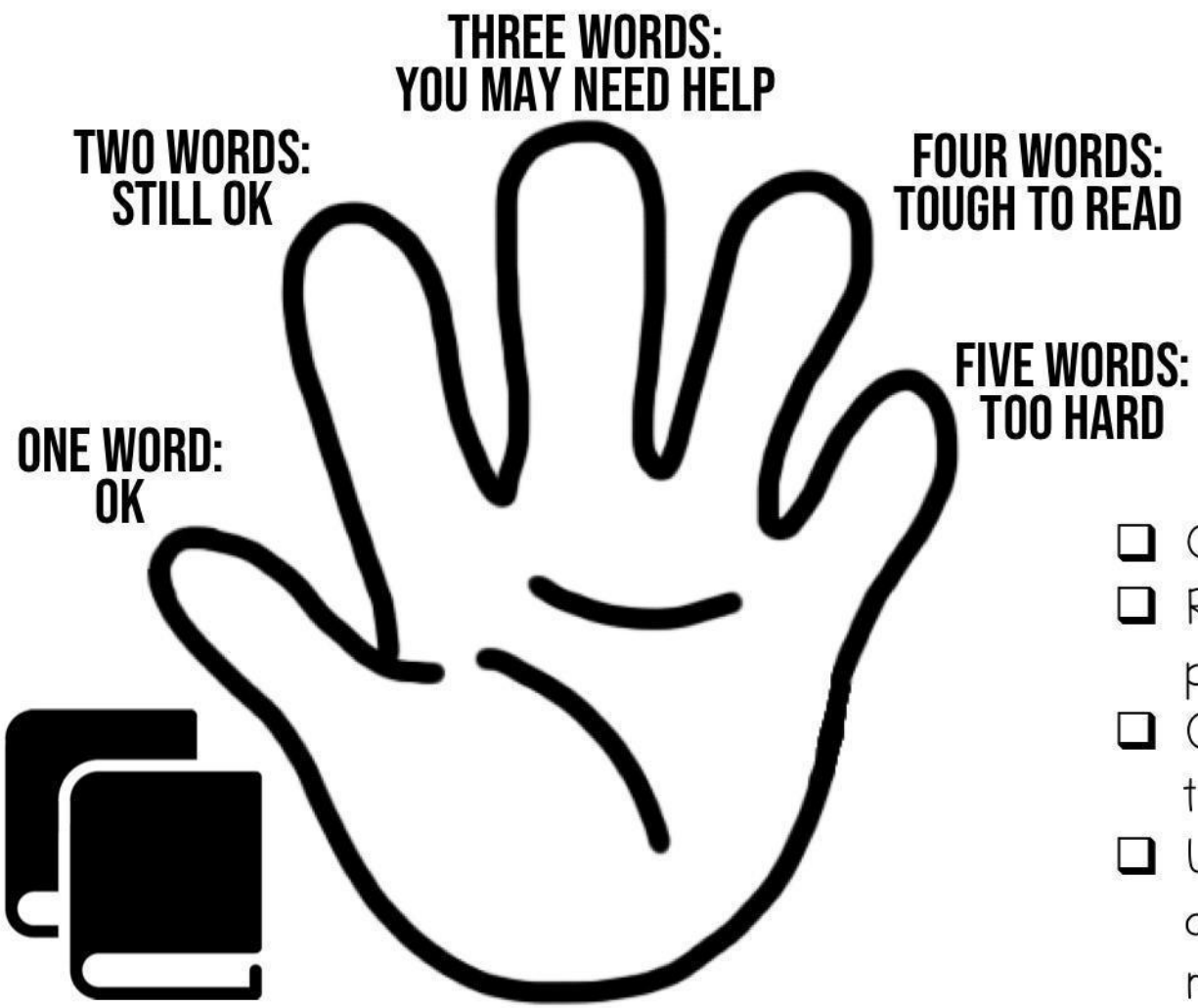

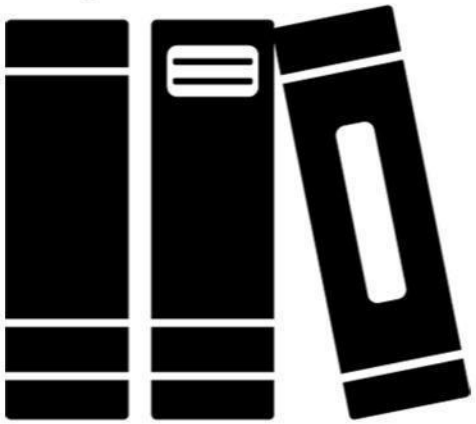

THE RULE OF FIVE

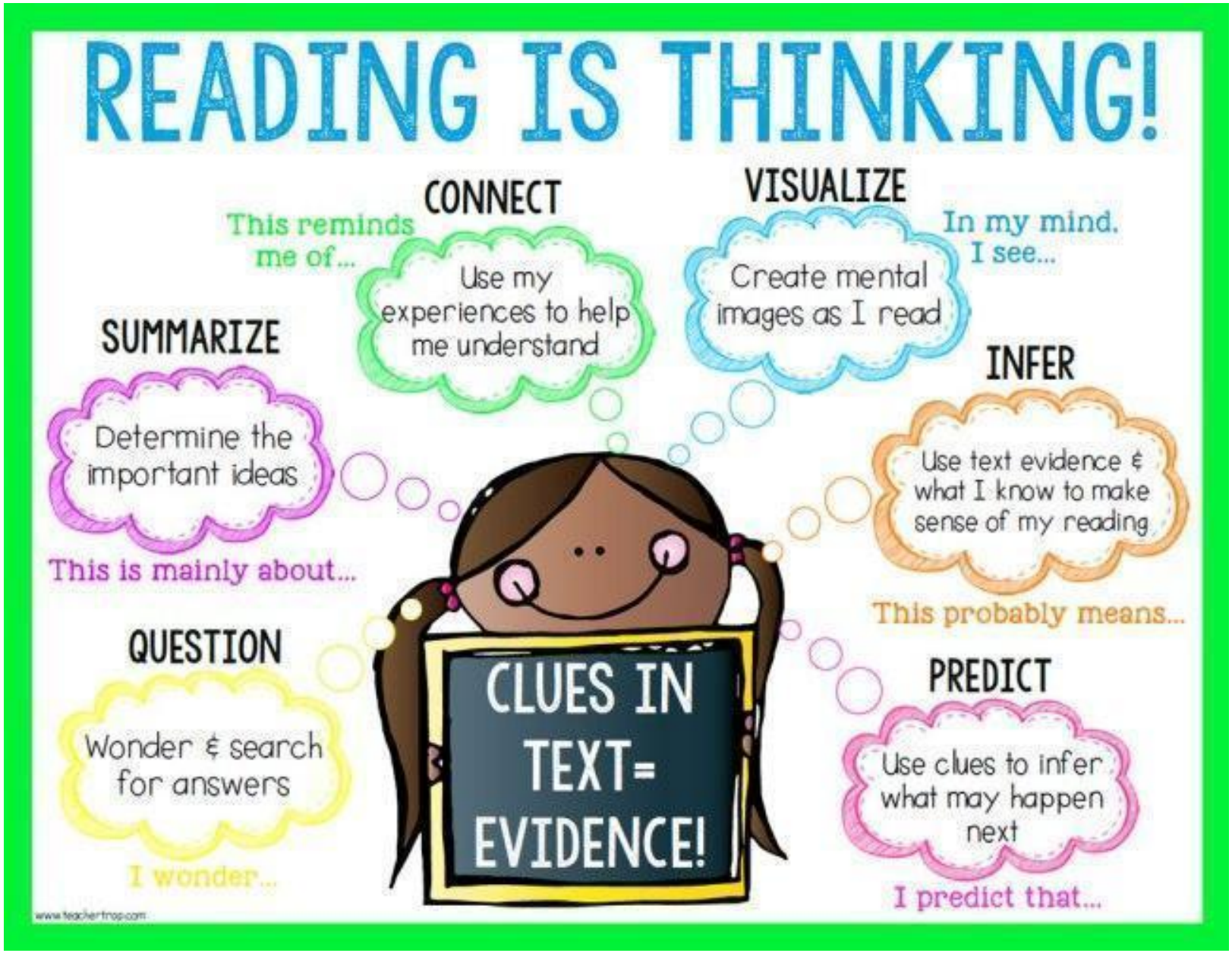

- ❑ Open the book to any page.
- ❑ Read the words on that page.
- ❑ Count the number of words that you cannot read.
- ❑ Use your fingers to help you decide if this a good book to read.

Created By: Deana Kahlenberg

READING IS THINKING!
CONNECT
This reminds me of...
Use my experiences to help me understand
VISUALIZE
In my mind, I see...
Create mental images as I read
SUMMARIZE
Determine the important ideas
This is mainly about...
INFER
Use text evidence & what I know to make sense of my reading
This probably means...
QUESTION
Wonder & search for answers
I wonder...
CLUES IN TEXT= EVIDENCE!
PREDICT
Use clues to infer what may happen next
I predict that...
www.teachertrap.com

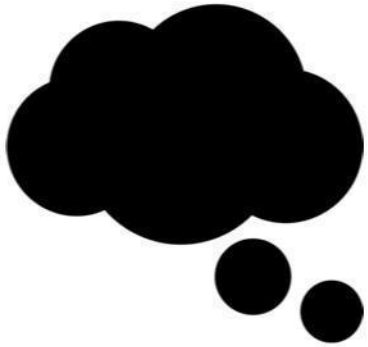

ASKING THE RIGHT QUESTIONS

When reading with your child, check for understanding by asking questions. Don't just ask questions at the end, it's important to check for understanding before, during and after reading. Here are some questions to ask!

BEGINNING	MIDDLE	END
❑ What do you think will happen in this story?	❑ What do you think will happen next?	❑ What was the title?
❑ What might be the problem?	❑ What can you tell me about the story so far?	❑ What was the problem/solution in the story?
❑ Where may be the setting of the story?	❑ How do you feel about the story so far?	❑ Why do you think the author wrote this book?
❑ What do you know about this topic?	❑ What questions do you have?	❑ What was your favorite/least favorite part?
❑ What does this story make you think of?	❑ Why do you think the character did that?	❑ What would you change about the story?
❑ What are you wondering?	❑ What would you have done?	❑ What will happen next?
❑ What does the title tell you?		

Created By: Deana Kahlenberg

10 WAYS TO BUILD VOCABULARY

1

Word of the Day:
Choose a new word each day to be the word of the day. Teach your child what it means. Use it for them throughout the day and encourage them to use it too!

2

Board Games:
Play board games that focus on using words such as Apples to Apples, Taboo, Blurt, Scattergories, or Boggle. Ask your child to use the words in a sentence. If they can't, model it for them.

3

Go Digital:
There are many different websites and mobile device applications (apps) that help kids practice new vocabulary. Check out these: Tiny Hands First Words, Bugs and Buttons, Endless Alphabet, Peek-a-boo Barn, My PlayHome.

4

Detective:
Find a word in a book that you don't know. Write it down, use the dictionary to look up the meaning. Try using the clues from the story to figure it out before you read the definition.

5

The Alphabet Game:
Give your child a category (ex. girl's names, foods, animals, etc.). Challenge them to the alphabet game. Go back and forth saying a word for each letter of the alphabet. A-alligator, B-bear, C-cat, D-dog, until someone can't think of anymore.

6

Make Your Own Dictionary:
Use a notebook or journal to make your own dictionary. Draw pictures to help you remember what the words mean instead of definitions.

7

Describe it:
How many words can you think of to describe it? While eating breakfast, lunch or dinner challenge your kiddo to describe how the food tastes, feels, smells or sounds using as many adjectives as they can.

8

Don't Say it!:
While riding in the car or sitting at home designate a "no-no" word that you can't say for the day (for example, mom or go). Instead of saying the word they must use a synonym.

9

Word Jar:
Create a word jar of words that are tricky when reading at home. Choose one word from the jar each week to learn and use in conversation.

10

Cut it Up:
Take an old newspaper or magazine and cut up words that are tricky to read. Glue them into a journal or on a piece of paper. Look up the definitions and use them in a sentence.

Created By: Deana Kahlenberg

Directions: During the months of June, July, and August, cross off or color in a square each time you give one of the following reading suggestions a try. How many times can you get "five in a row"? Can you fill the entire board?

June 2022

Read outside.	**Read a book with a number in the title.** **2 4 9 3 5**	**Read a book written by a favorite author.**	**Read to a pet.** 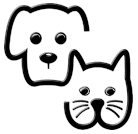	**Read while listening to music.** 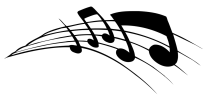
Read while it's raining. 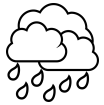	**Read with sunglasses on.** 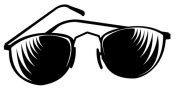	**Read in a bathtub.**	**Read a mystery.** 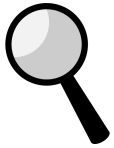	**Read a book with an animal on the cover.**
Your choice!	**Read in the dark with a flashlight.** 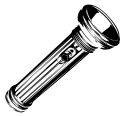	**Read under a table.** 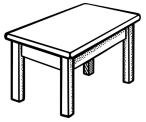	**Read while eating a snack.** 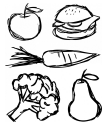	**Read while lying down.**
Read a fantasy story. 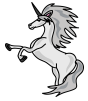	**Read a book of jokes or riddles.**	**Read while wearing a hat.** 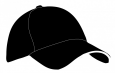	**Read with a friend.**	**Read a book that is humorous.** 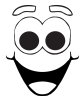
Read with a stuffed animal. 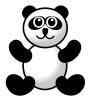	**Read with someone you love.** 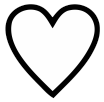	**Read with an accent.**	**Your choice!.**	**Read a book with a name in the title.**

July 2022

Read a scary or suspenseful book.	Read a book that has the word “the” in the title.	Read a book in a series.	Read with someone older than you.	Build a fort and read inside.
Read while eating fruit.	Read with a stuffed animal.	Read while sitting under a tree.	Your choice!	Read a book recommended to you by a friend.
Read while wearing red, white, and blue.	Read a biography.	Read with a family member.	Read right before you fall asleep.	Record yourself reading aloud.
Read a book that has a child as a main character.	Read a book on Zoom with a friend or family member.	Read while eating breakfast.	Read while sitting backwards on a chair.	Read a book involving sports.
Read in bed.	Your choice!	Read in the dark with a flashlight.	Read while having a picnic.	Read on a couch.

August 2022

Read in your pajamas.	Read a book by an author you've never read before.	Your choice!	Read while eating ice cream. 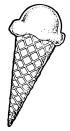	Read a story that took place long ago.
Read at a park. 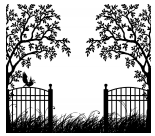	Read a magazine or news article. 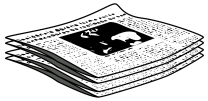	Read a book that makes you laugh.	Read some poems.	Read with someone younger than you.
Read a book you loved when you were little.	Read with a whisper voice.	Read with a stuffed animal. 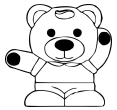	Read while enjoying a drink. 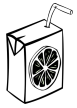	Read when you first wake up. 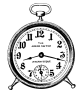
Read in your mom or dad's bed. 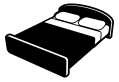	Read an entire book in one sitting.	Read like a storyteller.	Read to a pet. 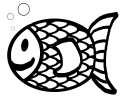	Hold a spoon and pretend to read into it like a microphone.
Read in the shade. 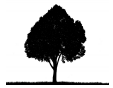	Read an adventure book.	Read two chapters. 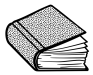	Read under an umbrella. 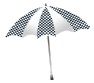	Your choice!

HOW TO GET BOOKS...FROM HOME!

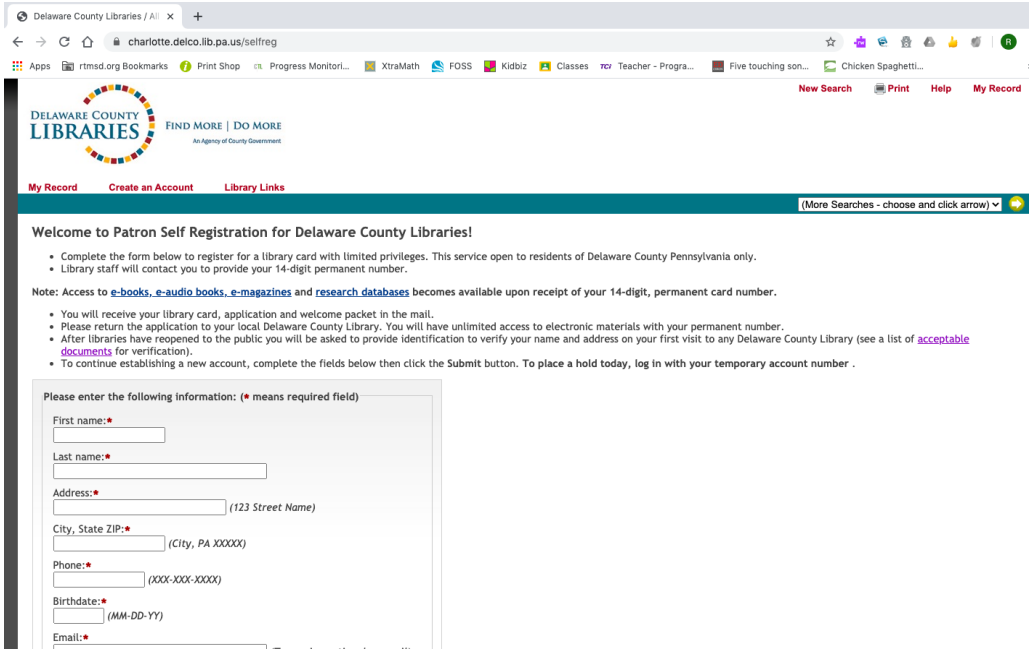

If you don't have a library card, get one here: https://charlotte.delco.lib.pa.us/selfreg!

In order for free access with a DCLS library card, patrons have to go through the www.delcolibraries.org website.
-->Click Explore Resources.
-->Scroll through the resources & click on the ones of interest.

Our highest recommendations for sites to get books are:
BookFlix
Hoopla
TrueFlix
Tumblebooks
Virtual Storytime
World Almanac for Kids
NoveList K-8 - book lists & reviews

Summer Reading Log

Log the minutes you read.

Minutes	Date	Book Title	Adult Initials

Summer Reading Log

Log the minutes you read.

Minutes	Date	Book Title	Adult Initials

Summer Reading Log

Log the minutes you read.

Minutes	Date	Book Title	Adult Initials

Summer Reading Log

Log the minutes you read.

Minutes	Date	Book Title	Adult Initials

Summer Reading Log

Log the minutes you read.

Minutes	Date	Book Title	Adult Initials

Summer Reading Log

Log the minutes you read.

Minutes	Date	Book Title	Adult Initials

Summer Reading Log

Log the minutes you read.

Minutes	Date	Book Title	Adult Initials

Summer Reading Log

Log the minutes you read.

Minutes	Date	Book Title	Adult Initials

Congratulations!
You are a
Math and
Reading

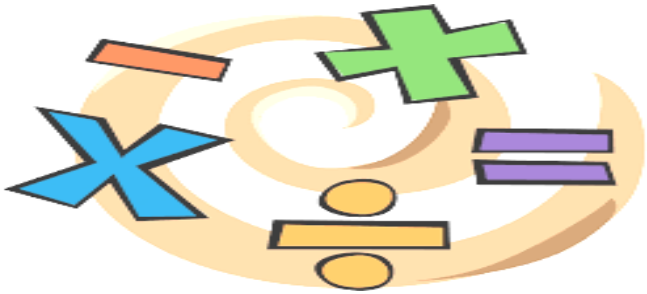

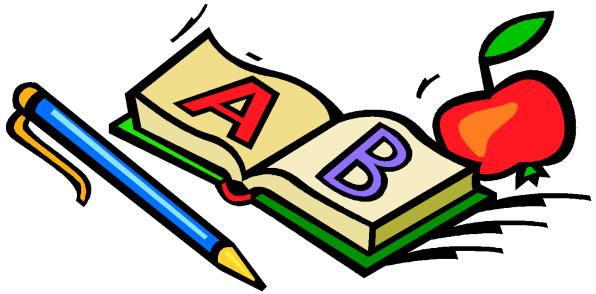

Champion !